QUARTERLY EXAMINATION 2025 - 26

MATHS
(RAINBOW SERIES)

Max. Marks: 100

Std - UKG

Time: 2 Hrs

Name of the Student:	Written	Oral	Total
Name of the School:			

I. Write the numbers 1 to 50 — 10

II.

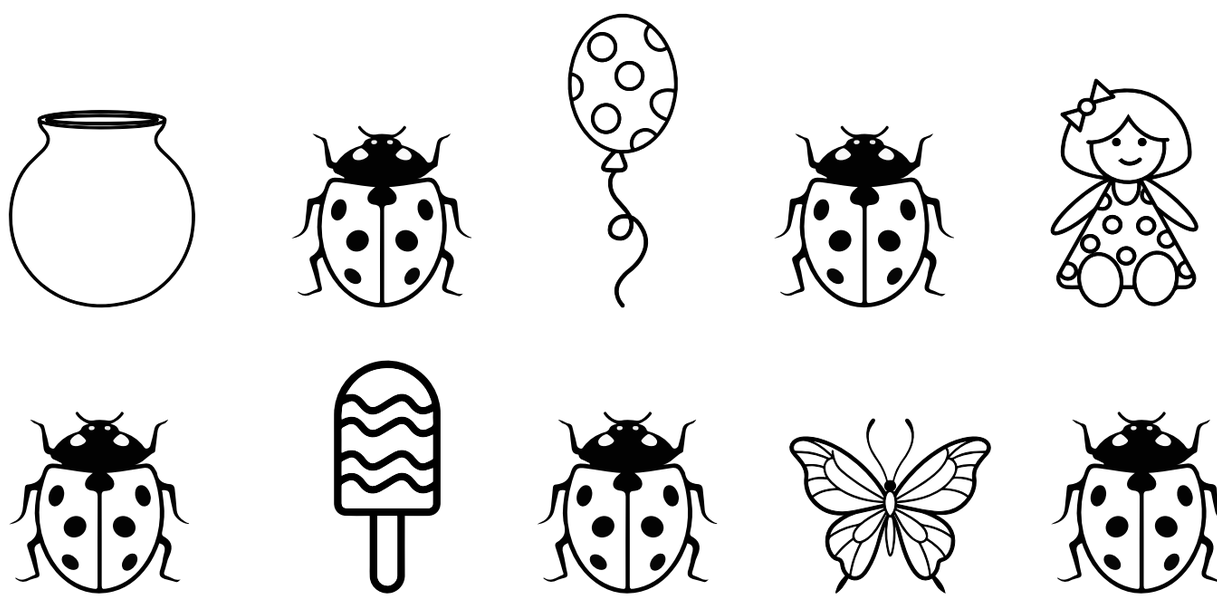

Circle the similar objects: — 5

III. Count and write: — 5 x 2 = 10

1. 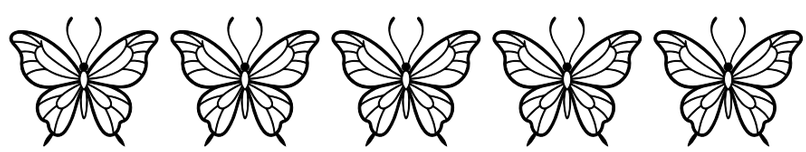

2. 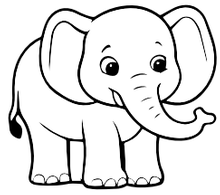

3. 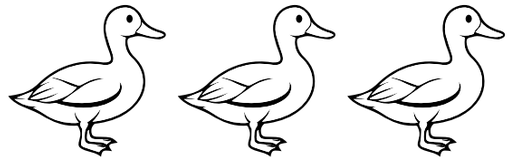

4. 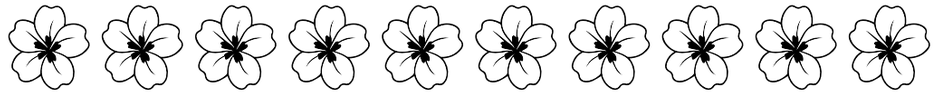

5. 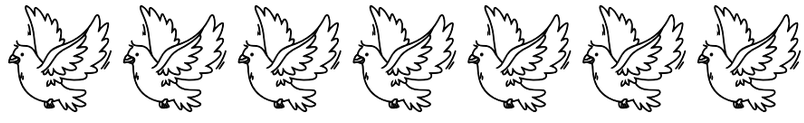

IV. Count the balloons & write the numbers in the box: 5 x 1 = 5

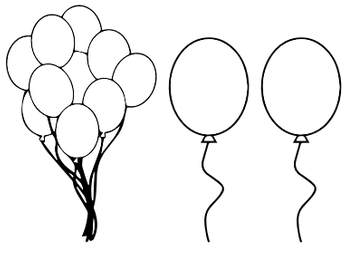

Tens ones

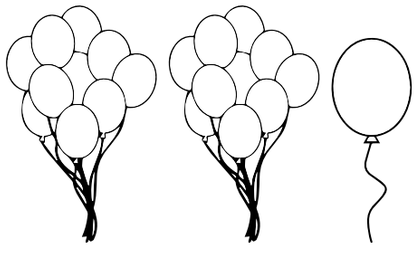

Tens ones

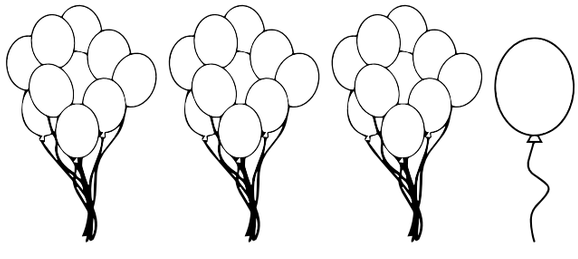

Tens ones

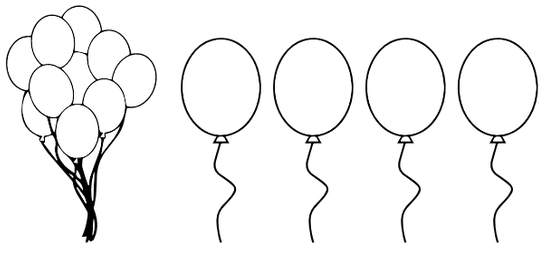

Tens ones

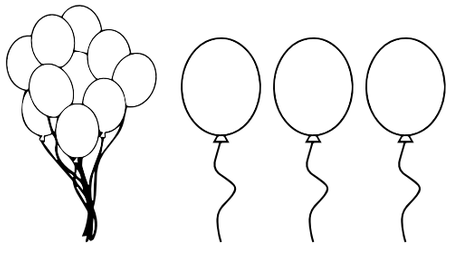

Tens ones

V. Count and write the numbers and their names:

5 x 2 = 10

1. 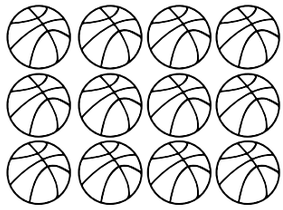

2. 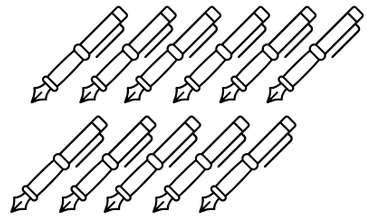

3. 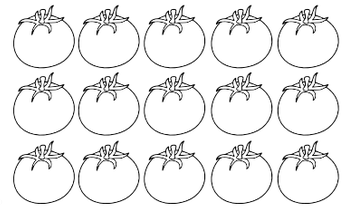

4. 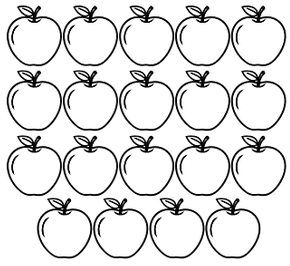

5. 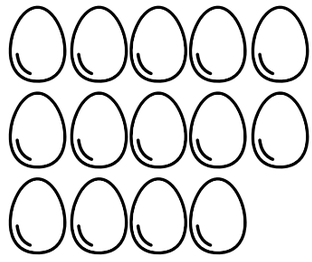

VI.

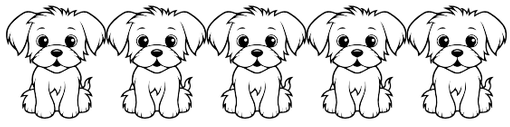

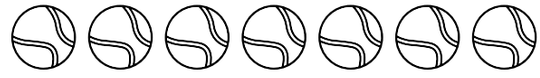

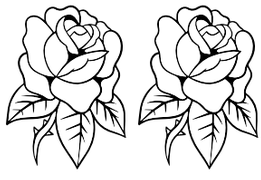

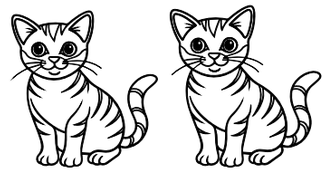

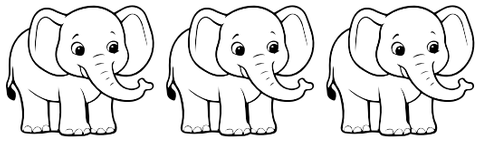

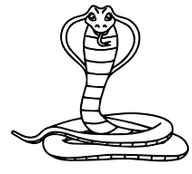

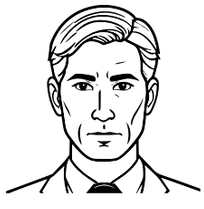

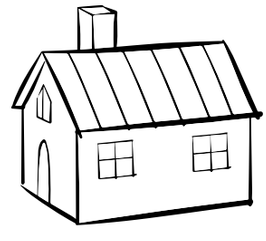

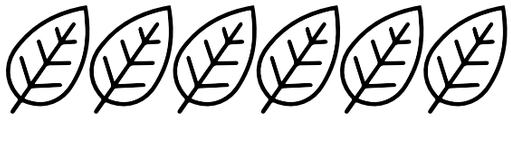

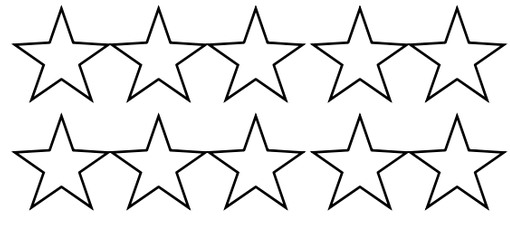

Count and compare greater than (>) less than (<) equal to (=) symbols:

5 x 2 = 10

VII.

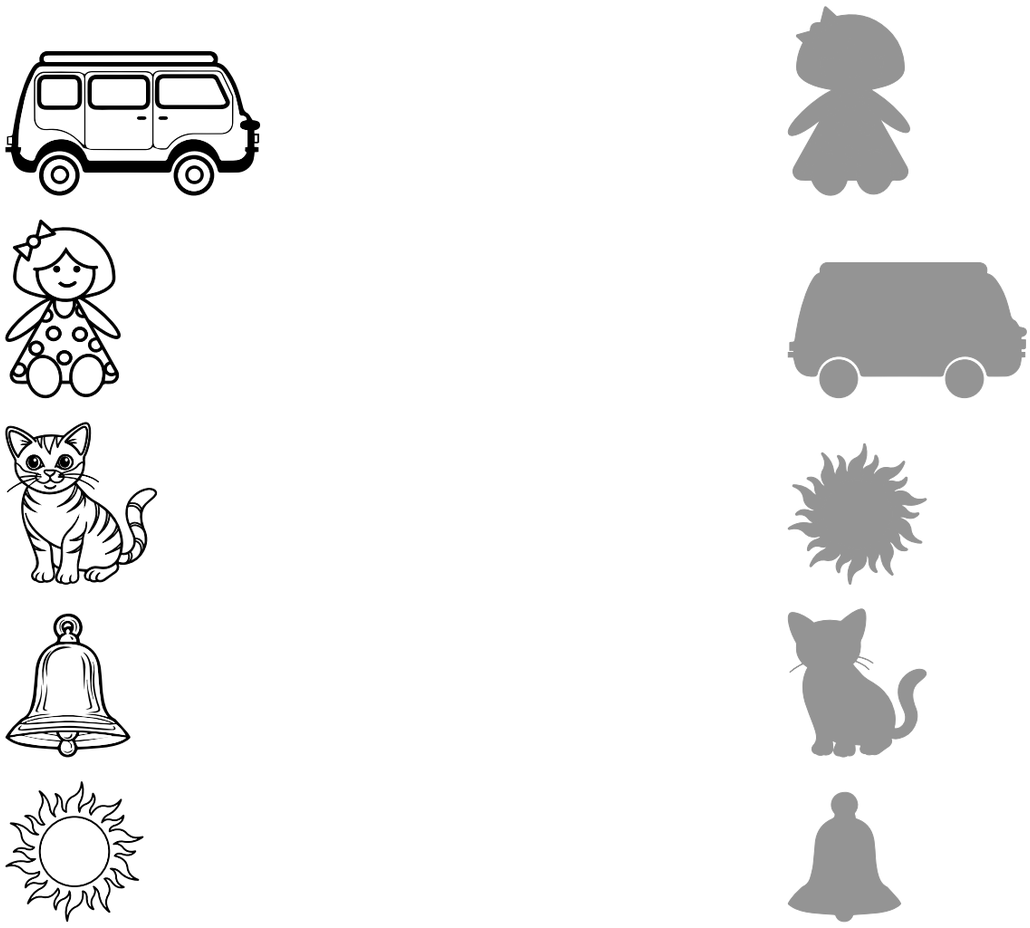

Draw a line to join the picture with the correct shape:

5 x 1 = 5

VIII.

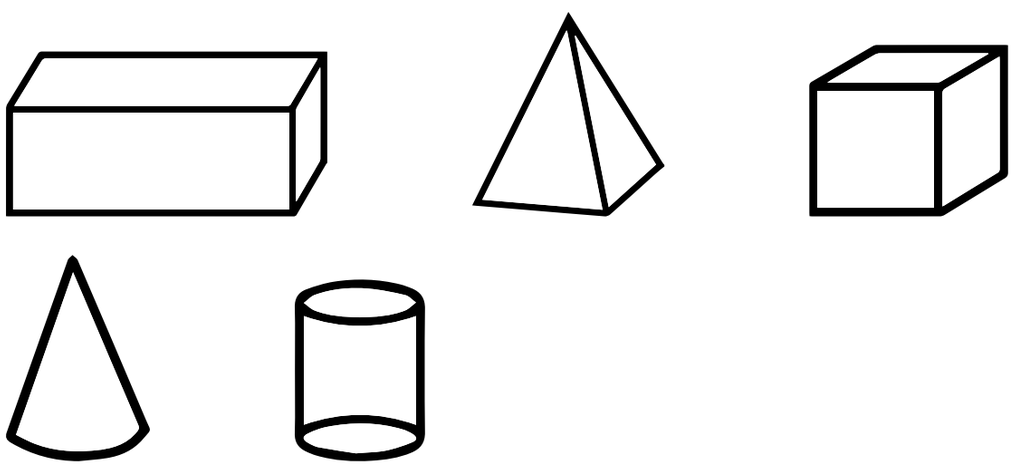

Colour the given shapes: **5**

IX. Oral: **40**

1. Tell numbers 1 to 100.
2. Spell the numbers name 1 to 10.
3. Identify the biggest, smallest, taller, shorter, longer, shorter.
4. Identify the same and different pictures.